Solving Inequalities

*Show all work!

Name: _____

Station 1

Station 2

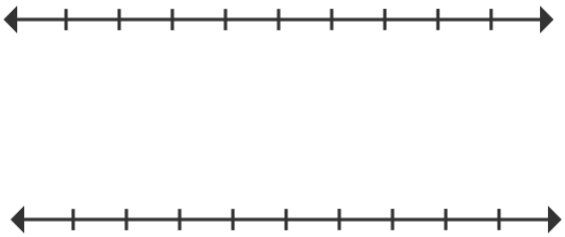

Station 3

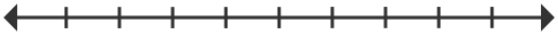

Station 4

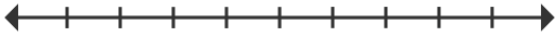

Station 5

Station 6

Describe (in words):

Correct (redo):

*Show all work!

Station 7

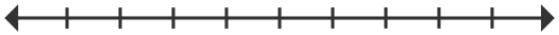

Station 8

Station 9

Describe (in words):

Correct (redo):

Station 10

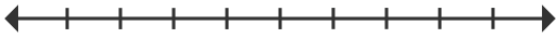

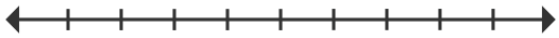

Station 11

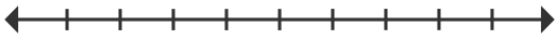

Station 12

Describe:

Correct: